1

Find the total cost of Monopoly (p12), a Dart Board (p48) and Paw Patrol Headphones (p100).

© Nollaig Shona 2018 www.nollaigshona.ie

2

Find the total cost of FIFA 19 Legacy Edition (p127), Thermo Supercar (p133) and a Chad Valley Baby Tablet (p156).

© Nollaig Shona 2018 www.nollaigshona.ie

3

How much does a Peppa Pig Playhouse (161), a Talking Globe (p168) and a Barbie Mermaid (p190) cost.

© Nollaig Shona 2018 www.nollaigshona.ie

4

A granny bought her grandchildren a Rocket Microphone (p205), a Helicopter (p216) and a Spider Man Scooter (p239). How much did they cost her?

© Nollaig Shona 2018 www.nollaigshona.ie

5

A grandad bought his grandchildren Don't Laugh (p250), a Transformer (p139) and a Fire Truck (p15). How much did the presents cost him?

© Nollaig Shona 2018 www.nollaigshona.ie

6

A man bought three gifts for his wife: an MP3 Player (p47), a Crystal Ball Bracelet (p63) and a Light-Up Mirror (p73). How much did he pay for the presents?

© Nollaig Shona 2018 www.nollaigshona.ie

7

A woman bought her husband three gifts: a Gold Plated Watch (p59), a Pro Beard Trimmer (p87) and a Recon 200 Headset (p134). How much did the presents cost?

© Nollaig Shona 2018 www.nollaigshona.ie

8

What is the total cost of a Ball Run (p143), a Paw Patrol Bike (p166) and an Ice-Cream Truck (p197).

© Nollaig Shona 2018 www.nollaigshona.ie

1

How much change is there from

€130

© Nollaig Shona 2018 www.nollaigshona.ie

1

How much change is there from

€155

© Nollaig Shona 2018 www.nollaigshona.ie

1

How much change is there from

€174

© Nollaig Shona 2018 www.nollaigshona.ie

1

How much change is there from

€200

© Nollaig Shona 2018 www.nollaigshona.ie

2

How much change is there from

€140

© Nollaig Shona 2018 www.nollaigshona.ie

2

How much change is there from

€165

© Nollaig Shona 2018 www.nollaigshona.ie

2

How much change is there from

€188

© Nollaig Shona 2018 www.nollaigshona.ie

2

How much change is there from

€200

© Nollaig Shona 2018 www.nollaigshona.ie

3

How much change is there from

€130

© Nollaig Shona 2018 www.nollaigshona.ie

3

How much change is there from

€154

© Nollaig Shona 2018 www.nollaigshona.ie

3

How much change is there from

€172

© Nollaig Shona 2018 www.nollaigshona.ie

3

How much change is there from

€190

© Nollaig Shona 2018 www.nollaigshona.ie

4

How much change is there from

€100

© Nollaig Shona 2018 www.nollaigshona.ie

4

How much change is there from

€125

© Nollaig Shona 2018 www.nollaigshona.ie

4

How much change is there from

€153

© Nollaig Shona 2018 www.nollaigshona.ie

4

How much change is there from

€200

© Nollaig Shona 2018 www.nollaigshona.ie

5

How much change is there from

€120

© Nollaig Shona 2018 www.nollaigshona.ie

5

How much change is there from

€154

© Nollaig Shona 2018 www.nollaigshona.ie

5

How much change is there from

€181

© Nollaig Shona 2018 www.nollaigshona.ie

5

How much change is there from

€199

© Nollaig Shona 2018 www.nollaigshona.ie

6

How much change is there from

€150

© Nollaig Shona 2018 www.nollaigshona.ie

6

How much change is there from

€166

© Nollaig Shona 2018 www.nollaigshona.ie

6

How much change is there from

€189

© Nollaig Shona 2018 www.nollaigshona.ie

6

How much change is there from

€199

© Nollaig Shona 2018 www.nollaigshona.ie

7

How much change is there from

€170

© Nollaig Shona 2018 www.nollaigshona.ie

7

How much change is there from

€182

© Nollaig Shona 2018 www.nollaigshona.ie

7

How much change is there from

€191

© Nollaig Shona 2018 www.nollaigshona.ie

7

How much change is there from

€200

© Nollaig Shona 2018 www.nollaigshona.ie

8

How much change is there from

€130

© Nollaig Shona 2018 www.nollaigshona.ie

8

How much change is there from

€145

© Nollaig Shona 2018 www.nollaigshona.ie

8

How much change is there from

€167

© Nollaig Shona 2018 www.nollaigshona.ie

8

How much change is there from

€195

© Nollaig Shona 2018 www.nollaigshona.ie

Answers

1. €118.97
2. €136.97
3. €123.97
4. €91.47
5. €110.47
6. €137.99
7. €160.47
8. €126.97

© Nollaig Shona 2018 www.nollaigshona.ie

Resources used in this file from:

https://www.teacherspayteachers.com/Store/Jax-And-Jake

© Nollaig Shona 2018 www.nollaigshona.ie

Follow-Up Answers

1. €11.03/€36.03/€55.03/€81.03
2. €3.03/€28.03/€51.03/€63.03
3. €6.03/€30.03/€48.03/€66.03
4. €8.53/€33.53/€61.53/€108.53
5. €9.53/€43.53/€70.53/€88.53
6. €12.01/€28.01/€51.01/€61.01
7. €9.53/€21.53/€30.53/€39.53
8. €3.03/€18.03/€40.03/€68.03

© Nollaig Shona 2018 www.nollaigshona.ie

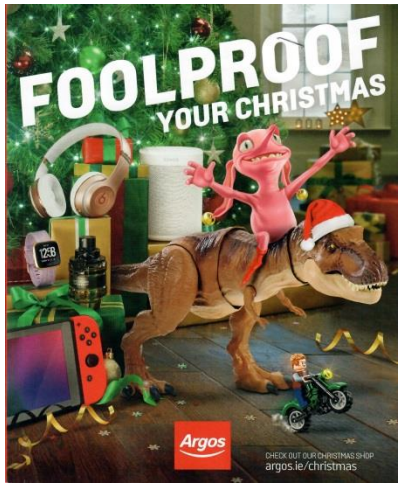

This practical seasonal maths activity is based on the Argos Christmas catalogue for 2018. There are plenty available in the store to give one to pupils to complete these task cards. This task would be suitable to group work or for Station Teaching in maths.

© Nollaig Shona 2018 www.nollaigshona.ie

1

Find the total cost of Monopoly (p12), a Dart Board (p48) and Paw Patrol Headphones (p100).

© Nollaig Shona 2018 www.nollaigshona.ie

2

Find the total cost of FIFA 19 Legacy Edition (p127), Thermo Supercar (p133) and a Chad Valley Baby Tablet (p156).

© Nollaig Shona 2018 www.nollaigshona.ie

3

How much does a Peppa Pig Playhouse (161), a Talking Globe (p168) and a Barbie Mermaid (p190) cost.

© Nollaig Shona 2018 www.nollaigshona.ie

4

A granny bought her grandchildren a Rocket Microphone (p205), a Helicopter (p216) and a Spider Man Scooter (p239). How much did they cost her?

© Nollaig Shona 2018 www.nollaigshona.ie

5

A grandad bought his grandchildren Don't Laugh (p250), a Transformer (p139) and a Fire Truck (p15). How much did the presents cost him?

© Nollaig Shona 2018 www.nollaigshona.ie

6

A man bought three gifts for his wife: an MP3 Player (p47), a Crystal Ball Bracelet (p63) and a Light-Up Mirror (p73). How much did he pay for the presents?

© Nollaig Shona 2018 www.nollaigshona.ie

7

A woman bought her husband three gifts: a Gold Plated Watch (p59), a Pro Beard Trimmer (p87) and a Recon 200 Headset (p134). How much did the presents cost?

© Nollaig Shona 2018 www.nollaigshona.ie

8

What is the total cost of a Ball Run (p143), a Paw Patrol Bike (p166) and an Ice-Cream Truck (p197).

© Nollaig Shona 2018 www.nollaigshona.ie

1

How much change is there from

€130

© Nollaig Shona 2018 www.nollaigshona.ie

1

How much change is there from

€155

© Nollaig Shona 2018 www.nollaigshona.ie

1

How much change is there from

€174

© Nollaig Shona 2018 www.nollaigshona.ie

1

How much change is there from

€200

© Nollaig Shona 2018 www.nollaigshona.ie

2

How much change is there from

€140

© Nollaig Shona 2018 www.nollaigshona.ie

2

How much change is there from

€165

© Nollaig Shona 2018 www.nollaigshona.ie

2

How much change is there from

€188

© Nollaig Shona 2018 www.nollaigshona.ie

2

How much change is there from

€200

© Nollaig Shona 2018 www.nollaigshona.ie

3

How much change is there from

€130

© Nollaig Shona 2018 www.nollaigshona.ie

3

How much change is there from

€154

© Nollaig Shona 2018 www.nollaigshona.ie

3

How much change is there from

€172

© Nollaig Shona 2018 www.nollaigshona.ie

3

How much change is there from

€190

© Nollaig Shona 2018 www.nollaigshona.ie

4

How much change is there from

€100

© Nollaig Shona 2018 www.nollaigshona.ie

4

How much change is there from

€125

© Nollaig Shona 2018 www.nollaigshona.ie

4

How much change is there from

€153

© Nollaig Shona 2018 www.nollaigshona.ie

4

How much change is there from

€200

© Nollaig Shona 2018 www.nollaigshona.ie

5

How much change is there from

€120

© Nollaig Shona 2018 www.nollaigshona.ie

5

How much change is there from

€154

© Nollaig Shona 2018 www.nollaigshona.ie

5

How much change is there from

€181

© Nollaig Shona 2018 www.nollaigshona.ie

5

How much change is there from

€199

© Nollaig Shona 2018 www.nollaigshona.ie

6

How much change is there from

€150

© Nollaig Shona 2018 www.nollaigshona.ie

6

How much change is there from

€166

© Nollaig Shona 2018 www.nollaigshona.ie

6

How much change is there from

€189

© Nollaig Shona 2018 www.nollaigshona.ie

6

How much change is there from

€199

© Nollaig Shona 2018 www.nollaigshona.ie

7

How much change is there from

€170

© Nollaig Shona 2018 www.nollaigshona.ie

7

How much change is there from

€182

© Nollaig Shona 2018 www.nollaigshona.ie

7

How much change is there from

€191

© Nollaig Shona 2018 www.nollaigshona.ie

7

How much change is there from

€200

© Nollaig Shona 2018 www.nollaigshona.ie

8

How much change is there from

€130

© Nollaig Shona 2018 www.nollaigshona.ie

8

How much change is there from

€145

© Nollaig Shona 2018 www.nollaigshona.ie

8

How much change is there from

€167

© Nollaig Shona 2018 www.nollaigshona.ie

8

How much change is there from

€195

© Nollaig Shona 2018 www.nollaigshona.ie

Answers

1. €118.97
2. €136.97
3. €123.97
4. €91.47
5. €110.47
6. €137.99
7. €160.47
8. €126.97

© Nollaig Shona 2018 www.nollaigshona.ie

Resources used in this file from:

https://www.teacherspayteachers.com/Store/Jax-And-Jake

© Nollaig Shona 2018 www.nollaigshona.ie

Follow-Up Answers

1. €11.03/€36.03/€55.03/€81.03
2. €3.03/€28.03/€51.03/€63.03
3. €6.03/€30.03/€48.03/€66.03
4. €8.53/€33.53/€61.53/€108.53
5. €9.53/€43.53/€70.53/€88.53
6. €12.01/€28.01/€51.01/€61.01
7. €9.53/€21.53/€30.53/€39.53
8. €3.03/€18.03/€40.03/€68.03

© Nollaig Shona 2018 www.nollaigshona.ie

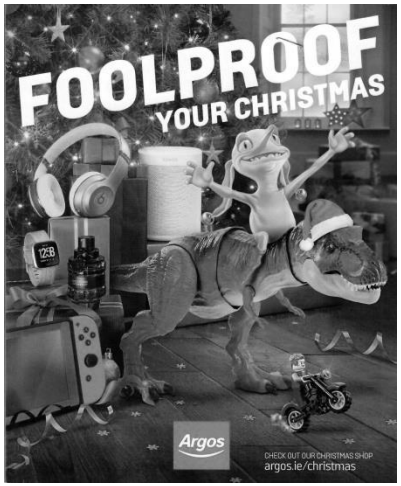

This practical seasonal maths activity is based on the Argos Christmas catalogue for 2018. There are plenty available in the store to give one to pupils to complete these task cards. This task would be suitable to group work or for Station Teaching in maths.

© Nollaig Shona 2018 www.nollaigshona.ie